More Key Signatures

Name: _____

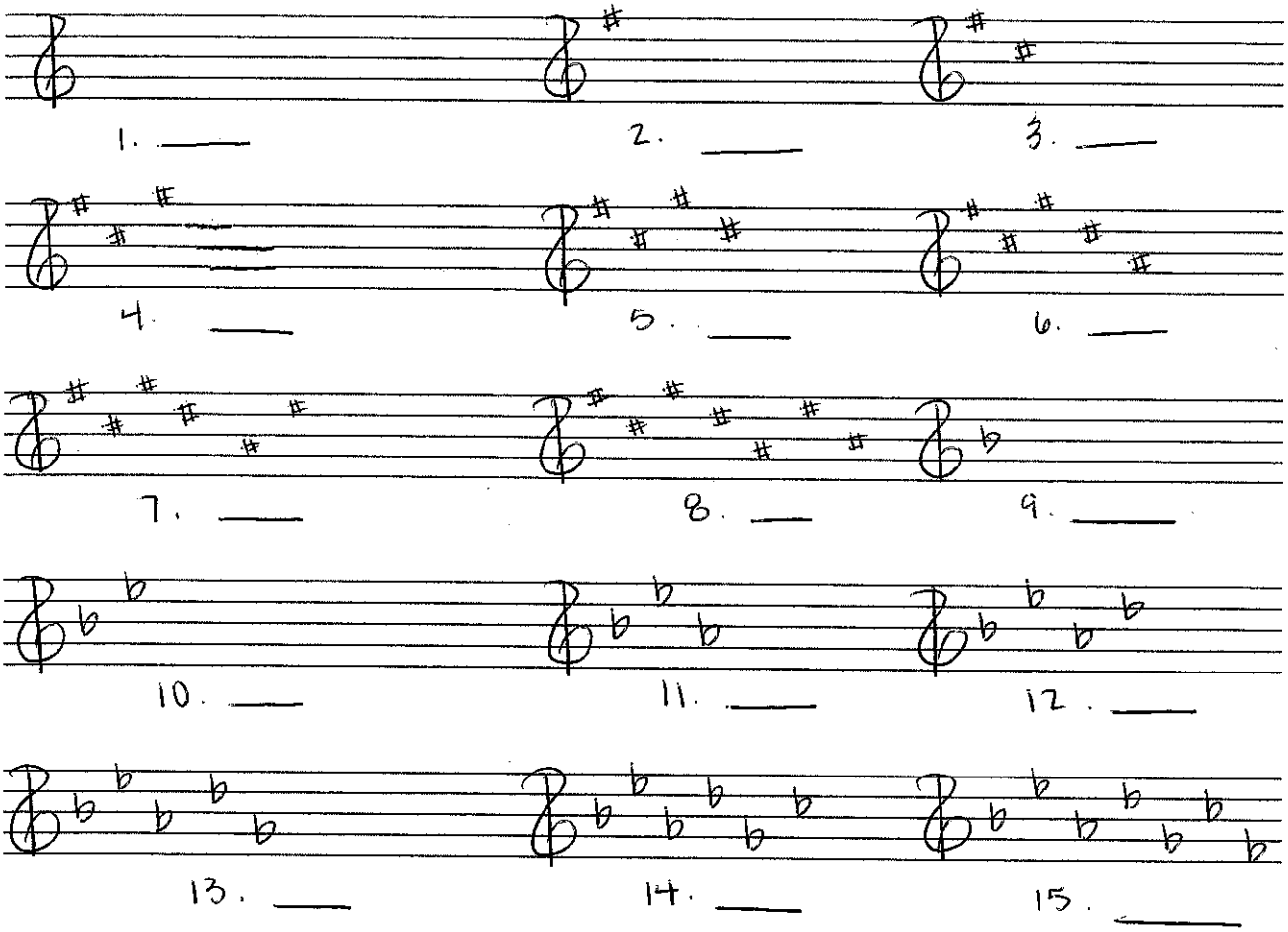

Last week you learned how to find DO (identify a key sig) using the #TI ♭FA method. Using this method, tell me what DO is for each of the following keys AND draw DO as a quarter note.

Remember the order of #'s: F C G D A E B

Order of ♭'s: B E A D G C F