INTERVALS REVIEW

Name: _____

1. An interval is the _____.
2. The quality of an interval is based on the key sig of the _____ note.

Identify the following intervals:

3.

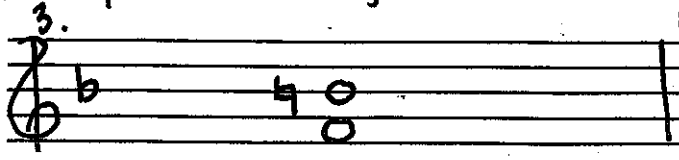

_____

4.

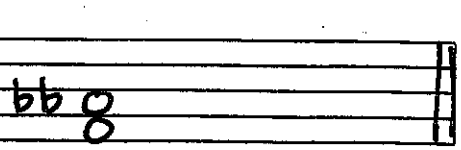

_____

5.

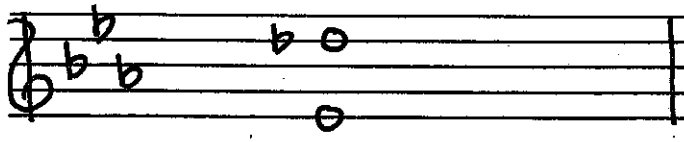

_____

6.

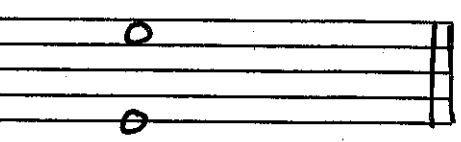

_____

7.

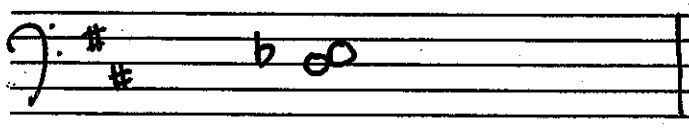

_____

8.

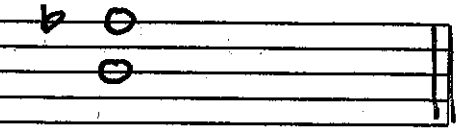

_____

9.

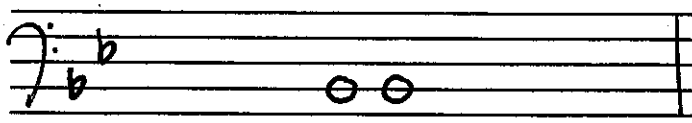

_____

10.

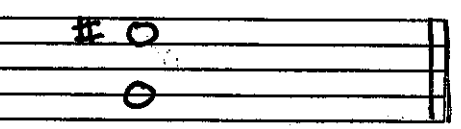

_____

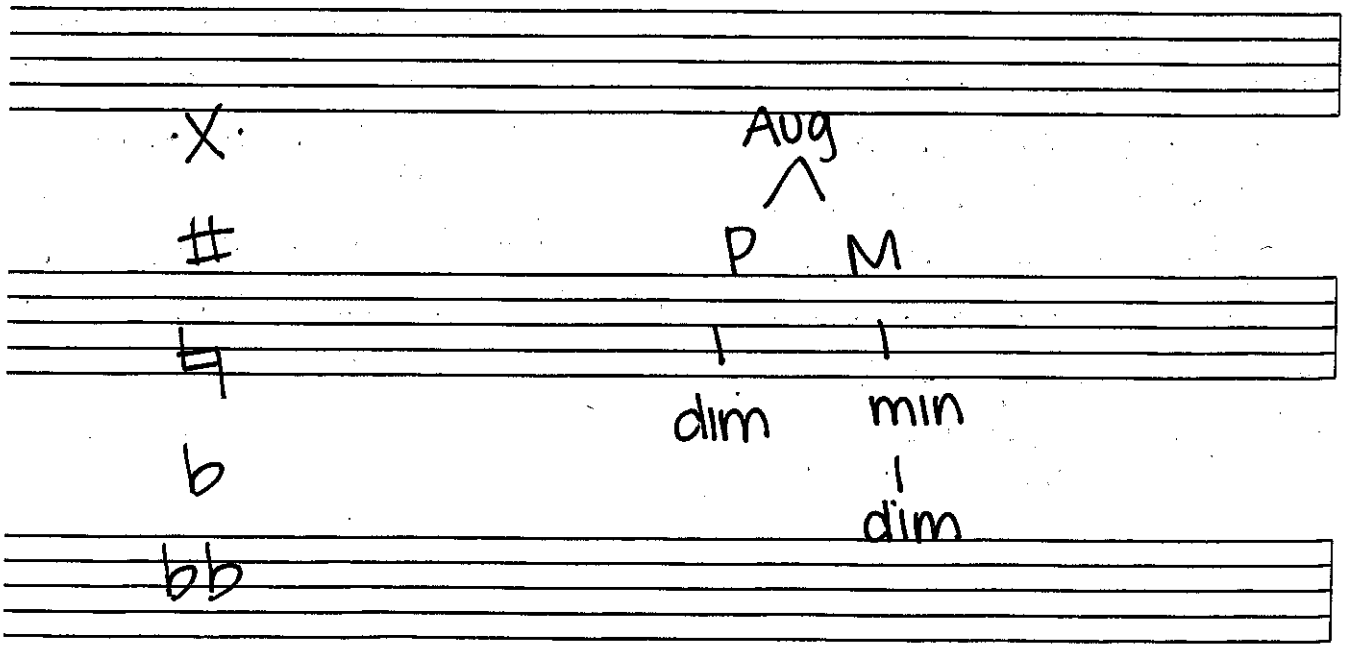